Shape Counting

puzzle 1

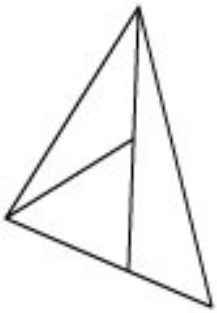

how many triangles can you count?

puzzle 2

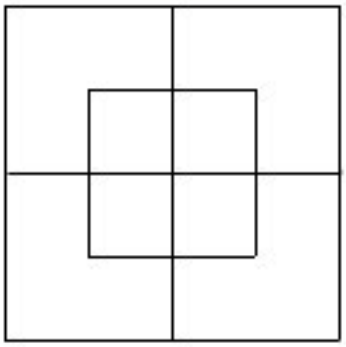

how many squares can you count?

puzzle 3

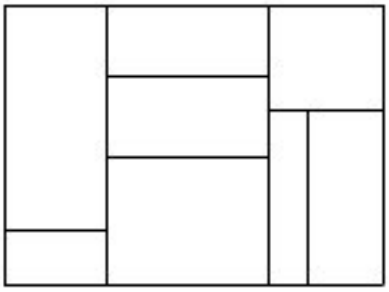

how many rectangles can you count?

HINTS:

puzzle 1: There are more than 3 triangles

puzzle 2: There are more than 5 squares

puzzle 3: There are more than 8 rectangles